Triangles or Not Triangles?

https://nrich.maths.org/14041

Now we're going to think about some other shape properties.

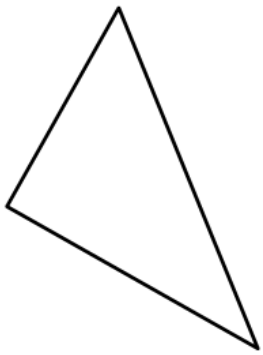

Here is a new shape:

What do you know about this shape?

How would you convince someone else that what you are thinking is true?

There are more shapes in this table:

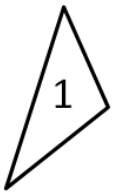	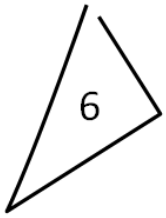
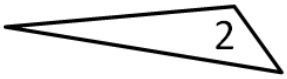	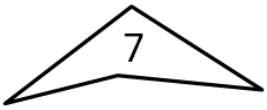
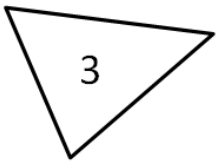	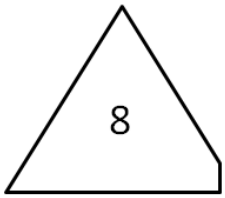
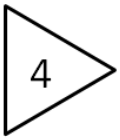	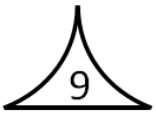
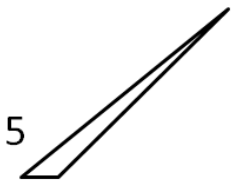	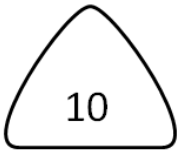

Which of these shapes are triangles?
Which aren't triangles?
How do you know?

1, 2, 3, 4, 5 are triangles... 6, 7, 8, 9, 10 are not triangles